Name _____ Date _____ Period _____

Methods of Heat Transfer

Enrichment Activity

Decide whether each of the following diagrams illustrates *conduction, convection* or *radiation*. Write your answers in the spaces provided.

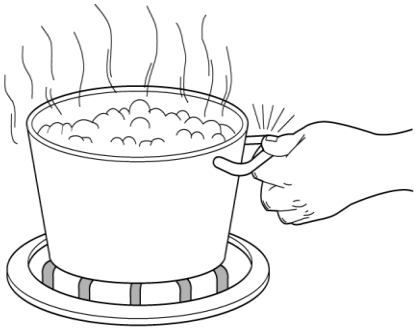

1. _____

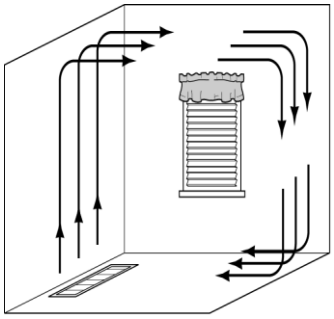

2. _____

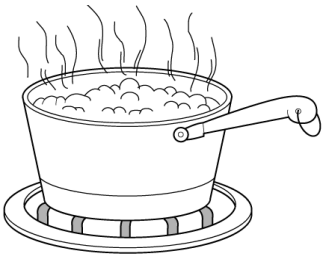

3. _____

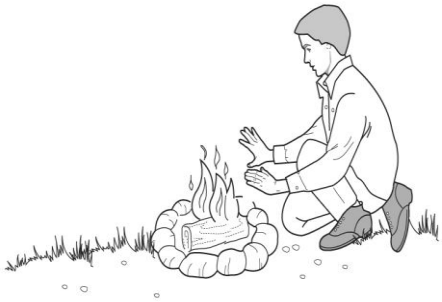

4. _____

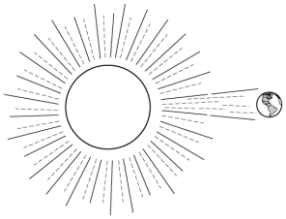

5. _____

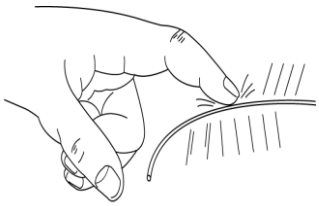

6. _____

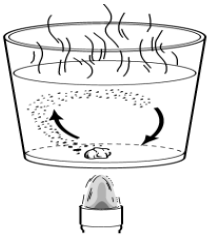

7. _____

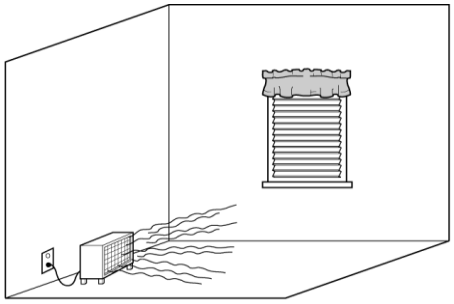

8. _____

(c) Thomson and Heinle. All rights reserved.